COLÉGIO APLICATIVO

VAMOS SOMAR OS CONJUNTOS DE FLORES.

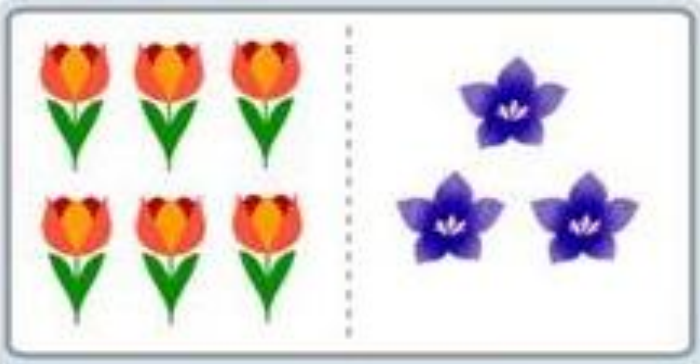

6 + 3 = ☐

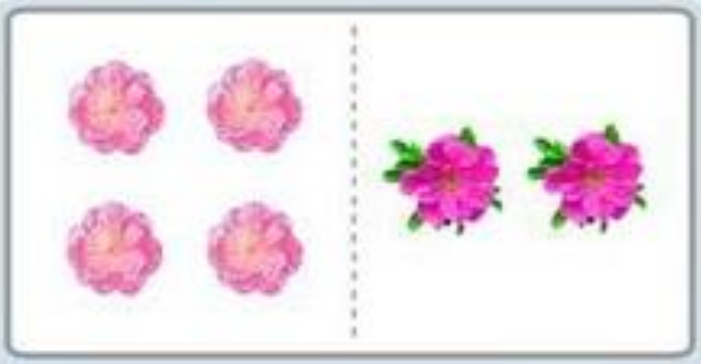

4 + 2 = ☐

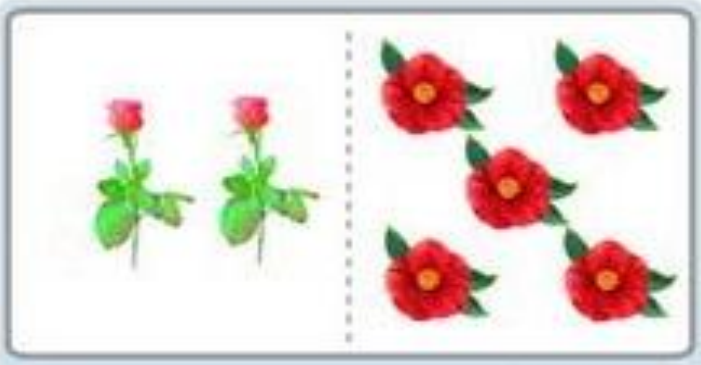

2 + 5 = ☐

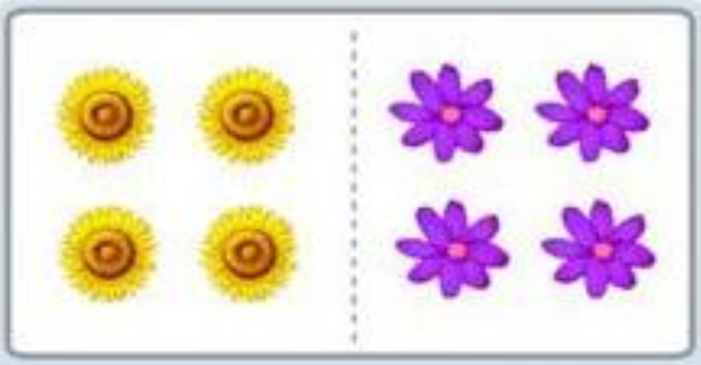

4 + 4 = ☐

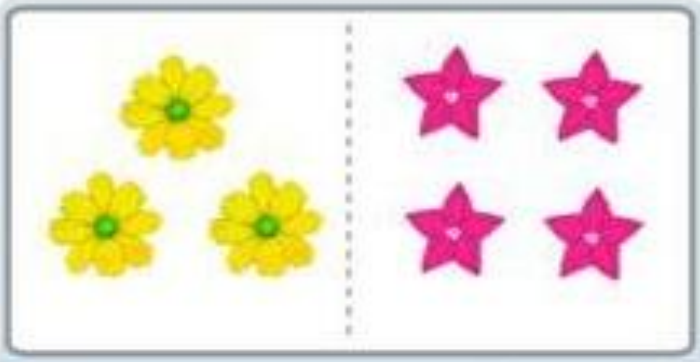

3 + 4 = ☐

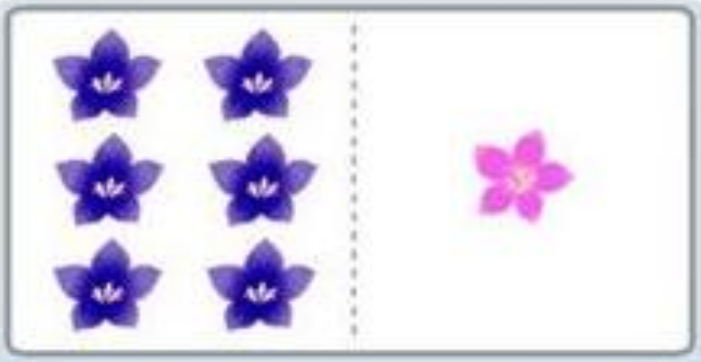

6 + 1 = ☐

NOME:_____ DATA: **05/04/2021**

JARDIM II - Prof.ª _____